TRIANGLE

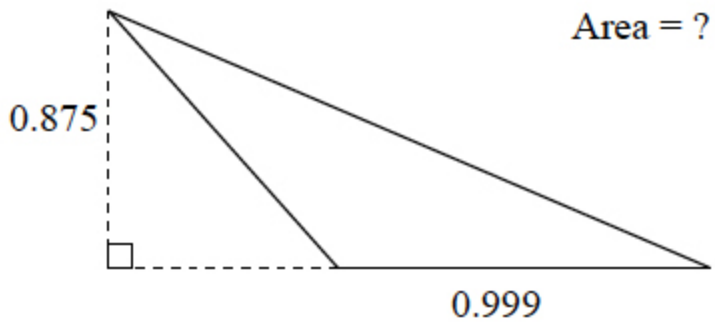

Area = ?

37=_____

ELLIPSE

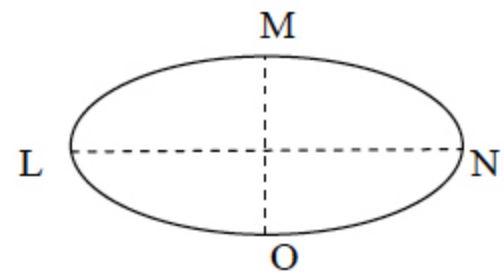

MO = 555
LN = 1212

Area = ?

38=_____

RIGHT TRIANGLE

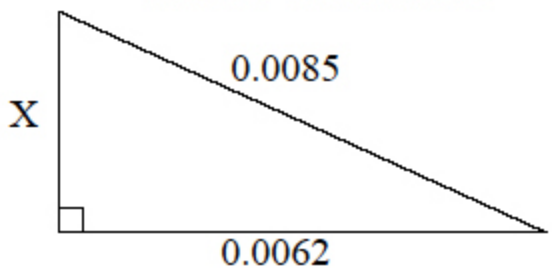

X = ?

49=_____

RIGHT TRIANGLE

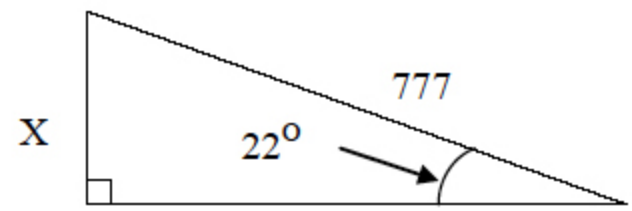

X = ?

50=_____

ELLIPTICAL SOLID

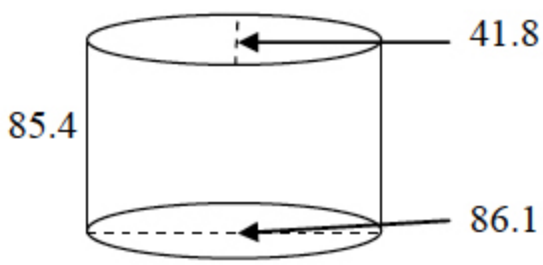

Volume = ?

61=_____

REGULAR PENTAGON

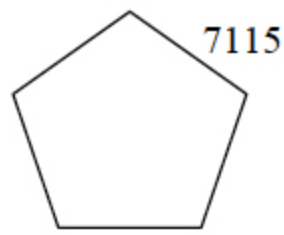

Area = ?

62=_____

CONE

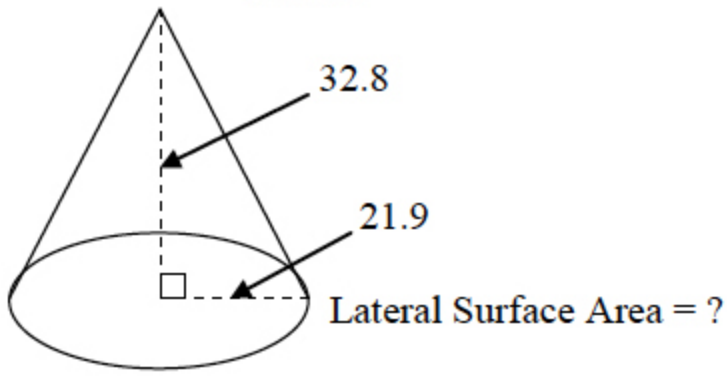

Lateral Surface Area = ?

73=_____

SQUARE AND CIRCLE

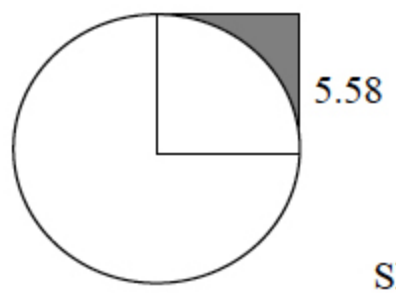

Shaded Area = ?

74=_____

Test 3

Drawing Answers

37. .437
38. 528000
49. .00581
50. 291
61. 241000
62. 8.71×10^7
73. 2710
74. 6.68